Anglo-Chinese School (Primary)

A Methodist Institution (Founded 1886)

SCIENCE WEIGHTED ASSESSMENT 4 2021
SCIENCE
PRIMARY FOUR

Name: _____ ( ) **Class: Primary 4** _____

Date: 28 October 2021 **Total time: 35 min**

INSTRUCTIONS TO CANDIDATES

1. Write your name, index number and class in the spaces provided
2. Do not turn this page until you are told to do so.
3. Follow all instructions carefully.
4. Answer all questions.

TOTAL	30
Parent's Signature	

This question paper consists of 10 printed pages including this cover page.

For more papers, go to: www.SeriousAboutSchool.com/onlineexams

Section A: (16 marks)

Make your choice (1, 2, 3 or 4) and write your answer in the brackets provided.

1 Matter is anything that has mass and occupies space.

Which one of the following is **not** matter?

(1) air
(2) soil
(3) water
(4) shadow ( )

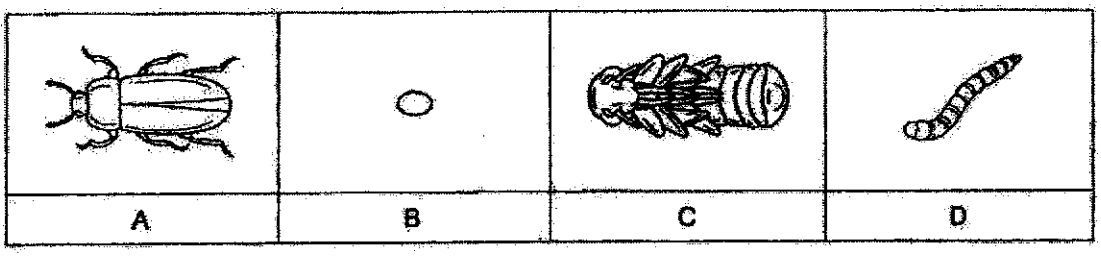

2 A, B, C and D are the various stages in the life cycle of a beetle.

Which of the following correctly shows the life cycle of a beetle?

(1)

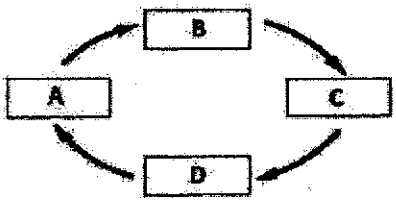

(2)

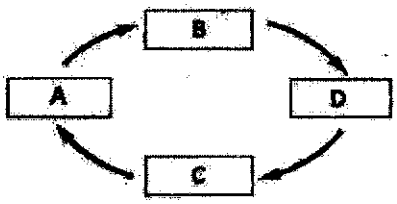

(3)

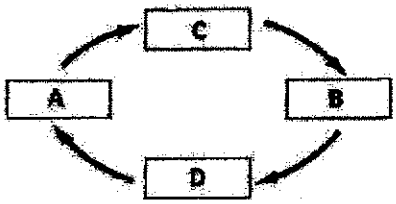

(4)

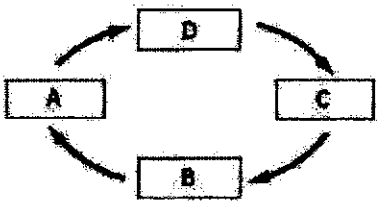

( )

For more papers, go to: www.SeriousAboutSchool.com/onlineexams

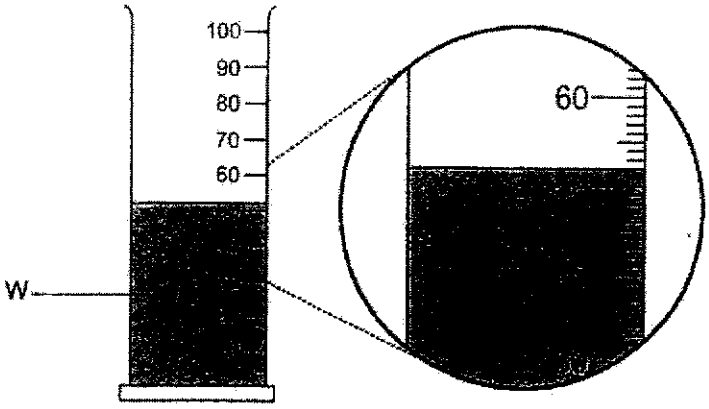

3 In the diagram, what is the volume of liquid W?

(1) 30 ml
(2) 50 ml
(3) 52 ml
(4) 62 ml ( )

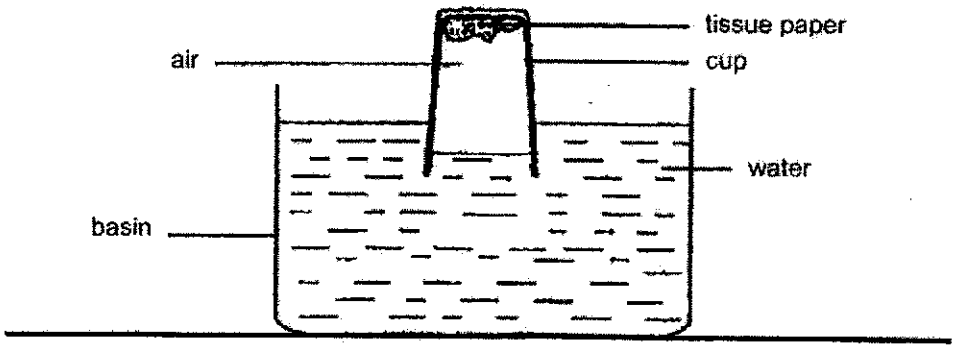

4 Alvin pasted a piece of dry tissue paper onto the base of a cup as shown. He pushed the cup completely into a basin of water and noticed that the paper remained dry.

Which property of matter does this experiment show?

(1) Air has mass.
(2) Air occupies space.
(3) Water does not occupy space.
(4) Water cannot take the shape of the cup. ( )

For more papers, go to: www.SeriousAboutSchool.com/onlineexams

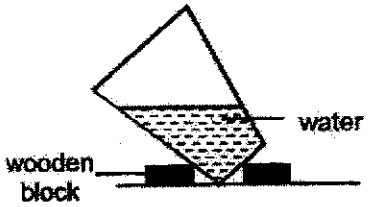

5 Jolene placed a cup of water into the freezer in the position as shown.

A day later, the water had frozen to form ice.

Which of the following shows the shape of the ice in the cup?

(1)

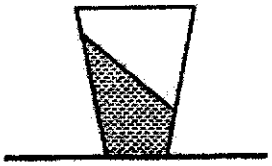

(2)

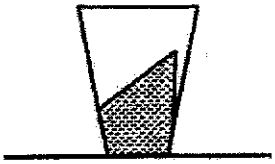

(3)

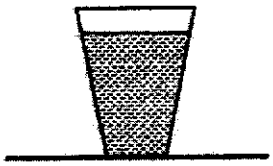

(4)

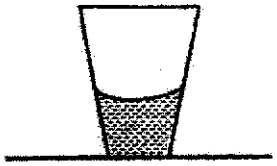

( )

6 David wrote the following statements about the life cycles of animals.

A A life cycle does not repeat itself.

B There are different stages in a life cycle.

C Different animals go through different life cycles.

D A life cycle ends when the animal becomes an adult.

Which statements are correct?

(1) A and C only

(2) A and D only

(3) B and C only

(4) B and D only ( )

For more papers, go to: www.SeriousAboutSchool.com/onlineexams

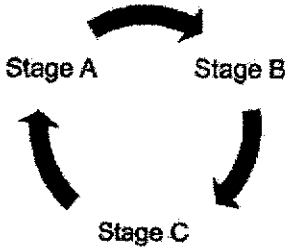

7 Study the life cycle of an animal shown.

Each letter, A, B and C, represents a particular stage in the life cycle of the animal. If stage C represents the egg stage, what does stage B represent?

(1) Pupa
(2) Adult
(3) Larva
(4) Nymph ( )

8 What are the similarities between an adult cockroach and its young?

A Both have a pair of wings.
B Both have a pair of feelers.
C Both have three pairs of legs.

(1) C only
(2) A and B only
(3) B and C only
(4) A, B and C ( )

For more papers, go to: www.SeriousAboutSchool.com/onlineexams

Section B: (14 marks)

Read each question carefully and write your answer in the spaces provided.

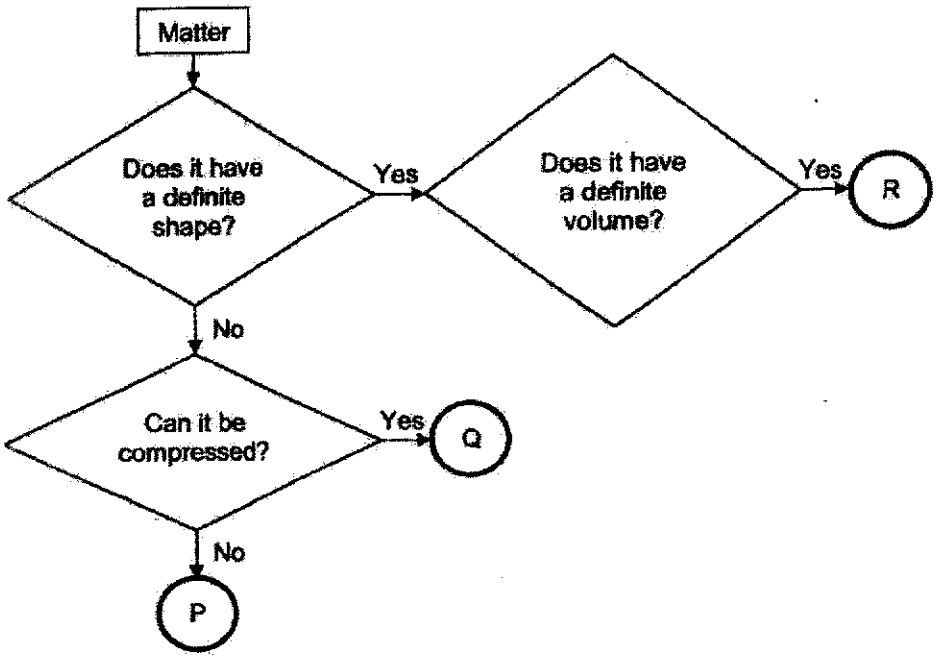

9 Study the flowchart below carefully.

(a) Based only on the flowchart above, write down

(i) **two** properties of Q; [2]

1. _____

2. _____

(ii) **one** difference between P and R. [1]

_____

_____

(Question 9 continues on the next page)

For more papers, go to: www.SeriousAboutSchool.com/onlineexams

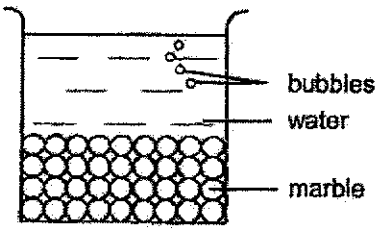

Bubbles were observed when water was poured into a container of marbles as shown below.

(b) Which state of matter, P, Q or R, were the bubbles most likely to be in? **[1]**

_____

(c) Explain why bubbles were observed. **[1]**

_____

_____

5

For more papers, go to: www.SeriousAboutSchool.com/onlineexams

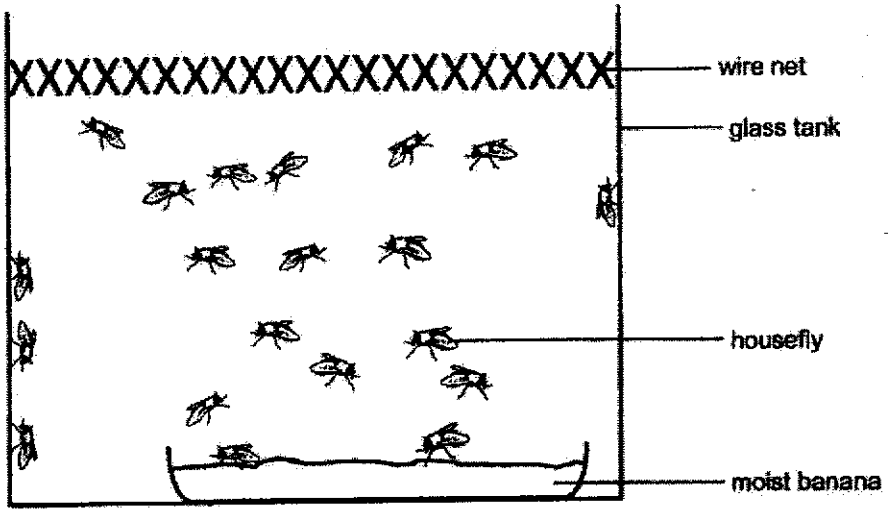

10 Alex wanted to find out about the life cycle of houseflies. He placed 20 adult houseflies in the set-up as shown.

(a) Alex placed moist banana in the glass tank. Give reasons how the moist banana ensured that the houseflies survived. [1]

_____

(b) Other than the reasons stated in (a), state **one** other condition present in the set-up that ensured the survival of the houseflies. [1]

_____

(Question 10 continues on the next page)

For more papers, go to: www.SeriousAboutSchool.com/onlineexams

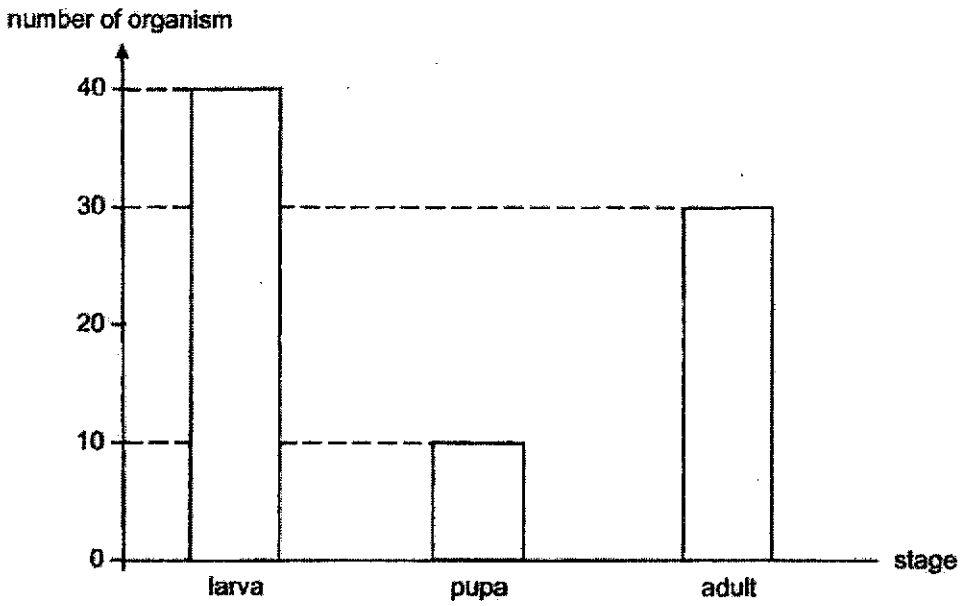

After three weeks, Alex found larva and pupa, together with the adult houseflies in the set-up. He counted them and drew the graph below.

(c) Explain how the larva appeared in the set-up. [1]

_____

(d) To obtain the results above, Alex counted the number of larva, pupa and adults four times. Give a reason why. [1]

_____

(e) Based on his results above, Alex concluded that the larva stage in the life cycle of the housefly is the longest. Do you agree with his conclusion? Explain why. [1]

_____

_____

5

For more papers, go to: www.SeriousAboutSchool.com/onlineexams

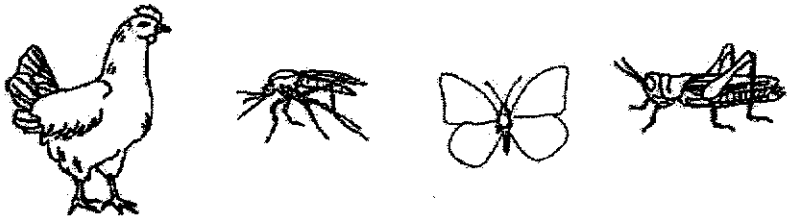

11 Classify the following animals according to the number of stages in their life cycle. [2]

Three stages	Four stages

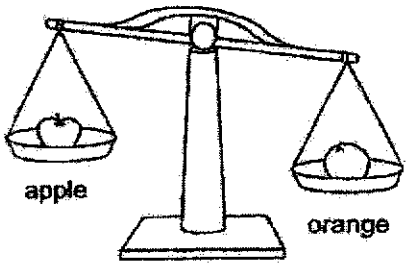

12 Gopal compares the mass of the three fruits. Study the diagrams below and circle the correct comparison.

(a) The apple (is heavier than / has the same mass as / is lighter than) the orange. [1]

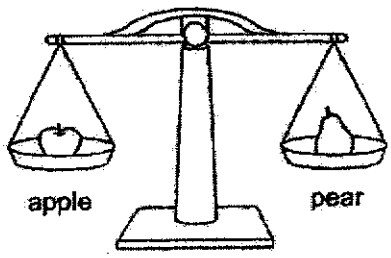

(b) The apple (is heavier than / has the same mass as / is lighter than) the pear. [1]

End of Paper

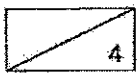

For more papers, go to: www.SeriousAboutSchool.com/onlineexams

SCHOOL : ANGLO -CHINESE SCHOOL
LEVEL : PRIMARY 4
SUBJECT : SCIENCE
TERM : WA 4

Q1	Q2	Q3	Q4	Q5	Q6	Q7	Q8	Q9	Q10
4	2	3	2	1	3	2	3		
Q11	Q12	Q13	Q14	Q15	Q16	Q17	Q18	Q19	Q20
Q21	Q22	Q23	Q24	Q25	Q26	Q27	Q28		

Q9	a) i. 1. Q does not have a definite shape 2. Q can be compressed. ii) R has a definite shape, but P does not b) Q. c) Water displaced the air between the marbles and the air escaped.
Q10	a) There was a food and water in moist banana for houseflies' survival. b) The houseflies had air c) Adult houseflies laid eggs which hatch and grew d) To make the results more reliable and to reduce human error e) No. Only the number of each type can be concluded.
Q11	

Three Stages	Four Stages
Chicken Grasshopper	Mosquito Butterfly

Q12	a) The apple is lighter than the orange b) The apple has the same mass as the pear

For more papers, go to: www.SeriousAboutSchool.com/onlineexams