CA2

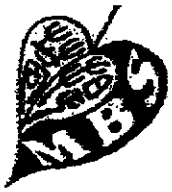

Maha Bodhi School

2021 Practice Paper WAQ

Mathematics

Primary 4

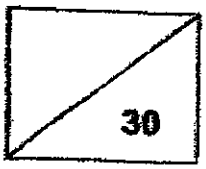

Name: _____ ( )

Class: Primary 4 _____ Duration: 40 minutes

Date: _____ Parent's Signature: _____

Section A (10 marks)

Questions 1 to 5 carry 2 marks each.
For each question, four options are given. One of them is the correct answer.
Make your choice (1, 2, 3 or 4) and write your choice in the bracket ( ) provided.

1. In 34 560, which digit is in the hundreds place?

   (1) 5
   (2) 6
   (3) 3
   (4) 4 ( )

2. 3 and 5 are factors of _____.

   (1) 12
   (2) 25
   (3) 30
   (4) 53 ( )

3. What is the number when 248.54 is rounded to 1 decimal place?

   (1) 248.0
   (2) 248.5
   (3) 248.6
   (4) 249.0 ( )

/ 6

For more papers, go to: www.SeriousAboutSchool.com/onlineexams

4.

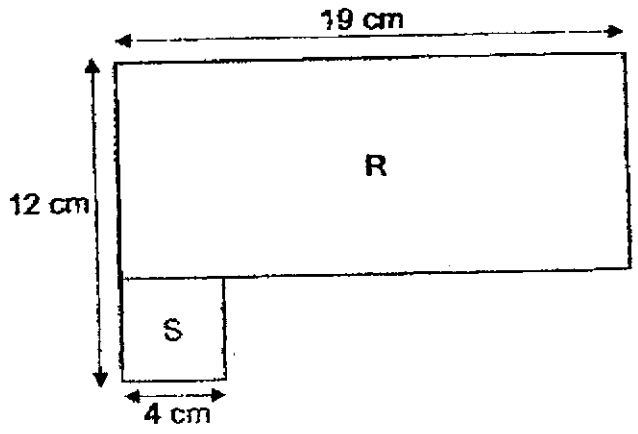

The figure is made up of a rectangle R and a square S.

Find the area of the figure.

(1) 152 cm^2

(2) 168 cm^2

(3) 244 cm^2

(4) 228 cm^2 ( )

5.

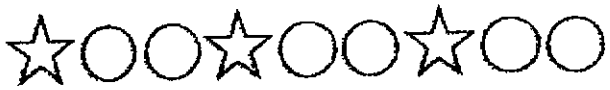

Tina used a total of 54 stars and circles to form a pattern as shown below. How many circles did she use?

(1) 6

(2) 18

(3) 36

(4) 108 ( )

/ 4

For more papers, go to: www.SeriousAboutSchool.com/onlineexams

Section B (12 marks)

Questions **6** to **11** carry 2 marks each.
Show your working clearly and write your answers in the spaces provided.
For questions which require units, give your answers in the units stated.

6. What number is 10 less than 10 000?

Ans: _____

7. Write 8 thousandths as a decimal.

Ans: _____

8. The perimeter of a rectangle is 70 cm. Its breadth is 7 cm.
What is the length of the rectangle?

Ans: _____ cm

9.

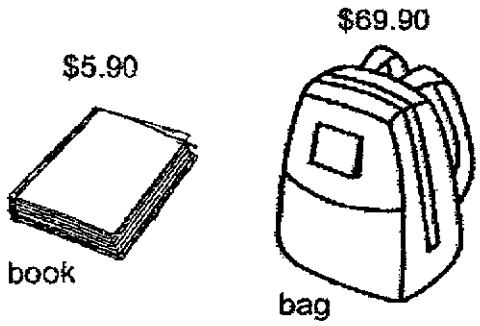

Grace has $29. How much **more** money does she need to buy the book and the bag?

Ans: $ _____

/ 8

For more papers, go to: www.SeriousAboutSchool.com/onlineexams

10. Lena has twice as much money as Michael. Nathan has $25 less than Michael. The three children have $195 altogether. How much money does Nathan have?

Ans: $ _____

11.

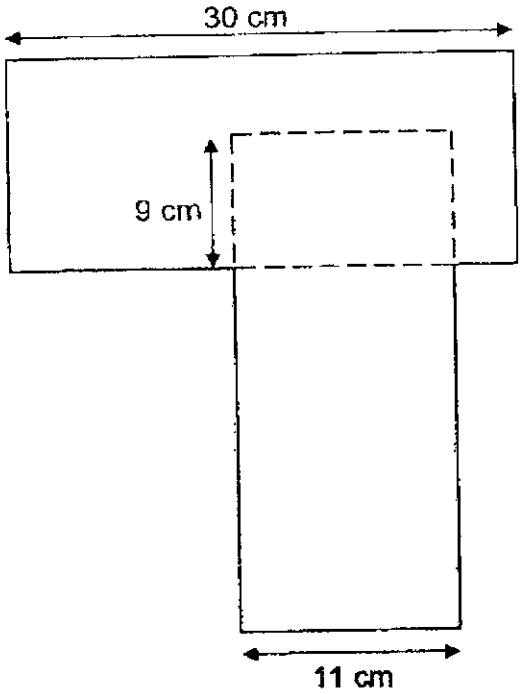

The figure is made up of two identical rectangles overlapping each other. Find the perimeter of the figure.

Ans: _____ cm

/ 4

For more papers, go to: www.SeriousAboutSchool.com/onlineexams

Section C (8 marks)

Questions **12** and **13** carry 4 marks each.
Show your working clearly and write your answers in the spaces provided. The number of marks available is shown in brackets [ ] at the end of each question or part-question.

12. Abby used 1.39 kg of flour to bake some muffins.

She used 0.9 kg less flour to bake a cake.

How much flour would she need to bake 6 such cakes?

Ans: _____ [4]

/ 4

For more papers, go to: www.SeriousAboutSchool.com/onlineexams

13. This year, Sarah is 5 years old and her uncle is 44 years old.
How old will her uncle be when he is 4 times as old as Sarah?

Ans: _____ [4]

/ 4

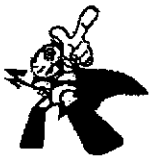

Remember to check your work!

~ End of Paper ~

This is the property of Maha Bodhi School.
No part of this should be duplicated without the permission of Maha Bodhi School.

For more papers, go to: www.SeriousAboutSchool.com/onlineexams

ANSWER KEY

YEAR : 2021
LEVEL : Primary 4
SCHOOL : Maha Bodhi School
SUBJECT : MATHEMATICS
TERM : Practice Paper

Section A (PAPER 1)

Q1	1	Q2	3	Q3	2	Q4	2	Q5	3

Section B (PAPER 1)

Q6	10000-10=9990	Q7	0.008
Q8	70-7-7=56 $56 \div 2 = 28$	Q9	69.90+5.90=75.80 75.80-29=46.80
Q10	195+25=220 $220 \div 4 = 55$ 55-25=30	Q11	30-9=21 30-11=19 30+11+19+21+11+21+11=124

Section C

Q12	1.39-0.9=0.49 $0.49 \times 6 = 2.94kg$	Q13	44-5=39 $39 \div 3 = 13$ $13 \times 4 = 52$

END

For more papers, go to: www.SeriousAboutSchool.com/onlineexams